Project Number: 2018-1-IT02-KA201-048274

# MONITORING TOOL

**Aim:** Detecting the Meaning of Volume in Solid improving the Visual-Spatial Skills

| | Arithmetic | Geometry | Algebra |
|---|---|---|---|
| **Memory** | | | |
| **Reasoning** | | | |
| **Visuospatial** | | X | |

All the small blocks are the same size. Which stack of blocks has different volume from the others?
Which of these cubes could be made by folding the figure above?

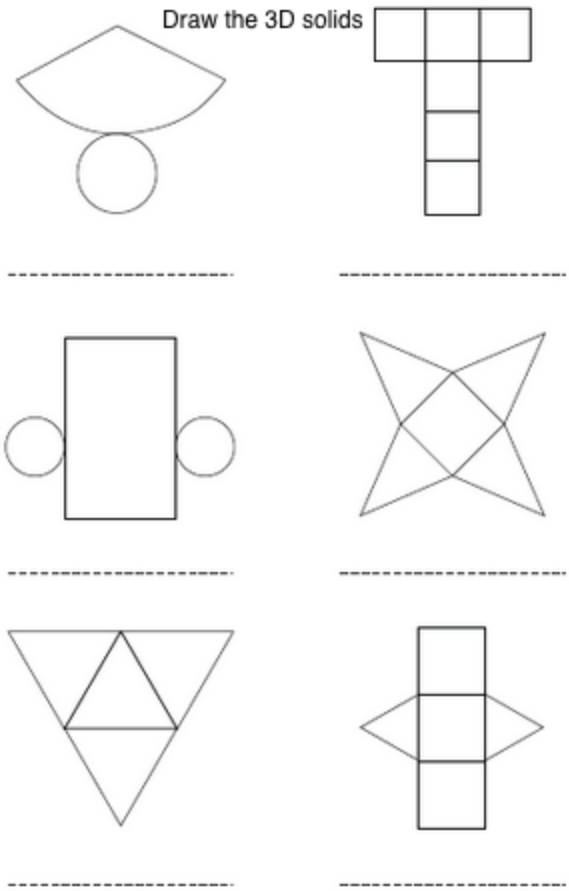

New exercise:

Co-funded by the Erasmus+ Programme of the European Union

The European Commission support for the production of this publication does not constitute an endorsement of the contents which reflects the views only of the authors, and the Commission cannot be held responsible for any use which may be made of the information contained therein.

Project Number: 2018-1-IT02-KA201-048274

New exercise:

Count the unit cubes and find the volume of each rectangular prism. 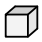 = 1 $ft^3$

1)

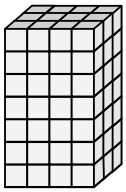

Volume = _____

2)

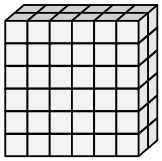

Volume = _____

3)

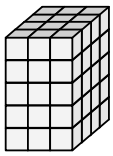

Volume = _____

4)

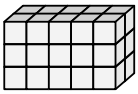

Volume = _____

5)

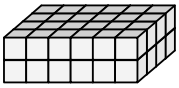

Volume = _____

6)

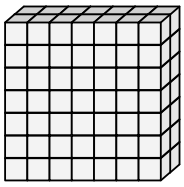

Volume = _____

7)

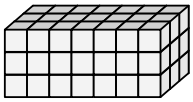

Volume = _____

8)

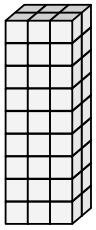

Volume = _____

9)

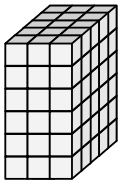

Volume = _____

Co-funded by the Erasmus+ Programme of the European Union

The European Commission support for the production of this publication does not constitute an endorsement of the contents which reflects the views only of the authors, and the Commission cannot be held responsible for any use which may be made of the information contained therein.